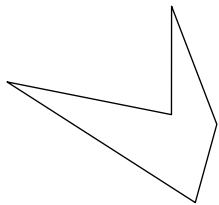


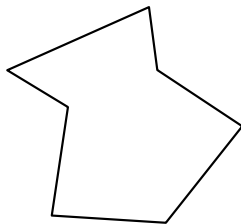


Identify the type of shape shown.


1)



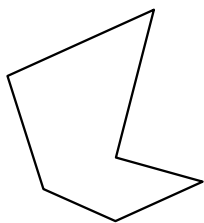
2)




3)



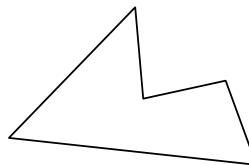
4)



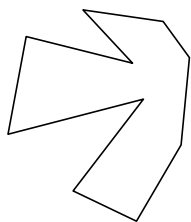
5)



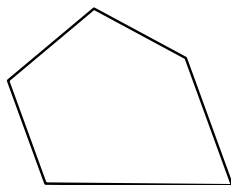
6)



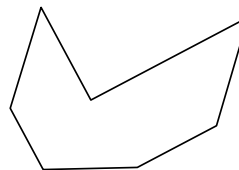
7)



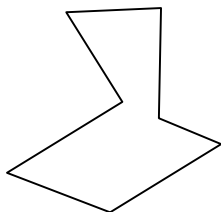
8)




9)



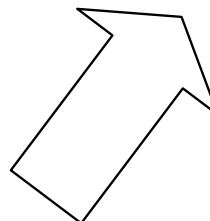
10)



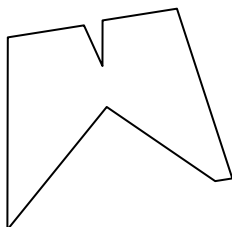
11)



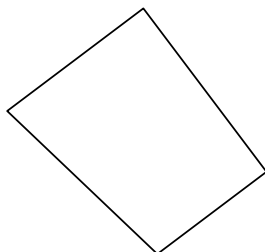
12)



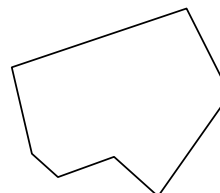
13)



14)



15)



Answers

1. _____

2. _____

3. _____

4. _____

5. _____

6. _____

7. _____

8. _____

9. _____

10. _____

11. _____

12. _____

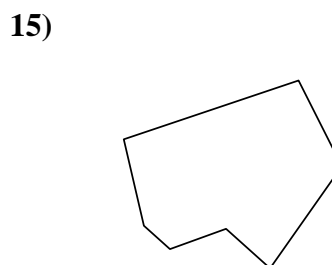
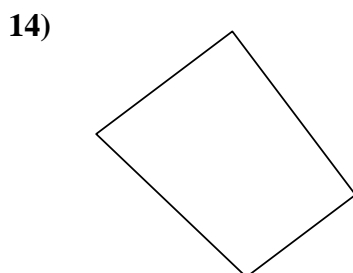
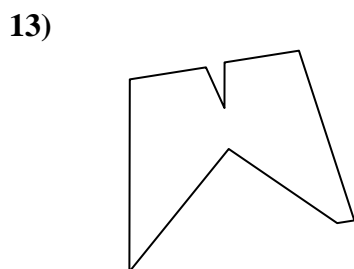
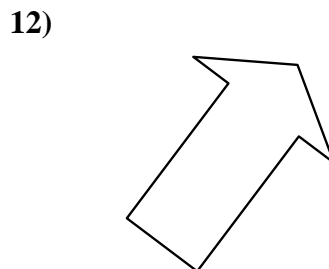
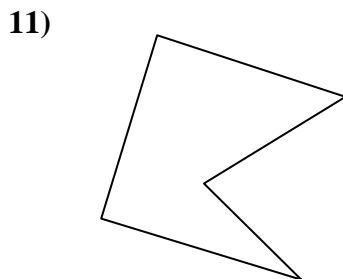
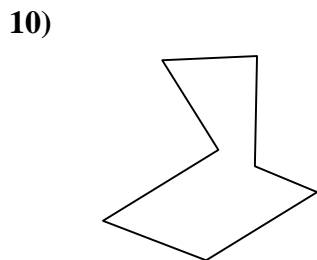

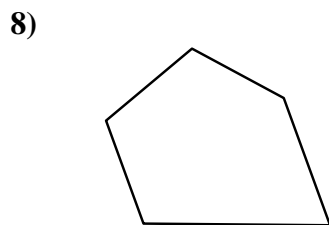
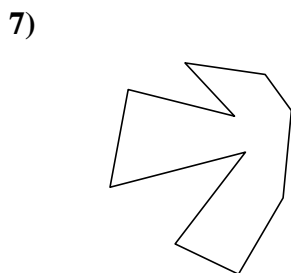
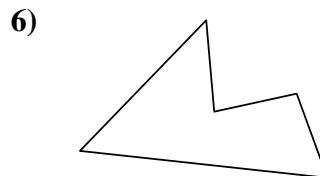
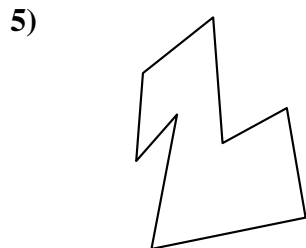
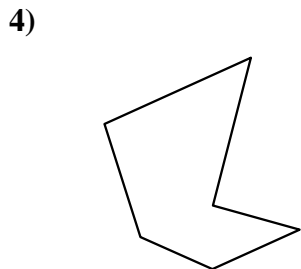


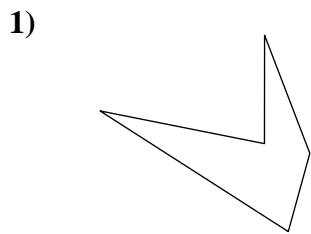
13. _____

14. _____

15. _____



Identify the type of shape shown.



Answers

1. pentagon

2. heptagon

3. nonagon

4. hexagon

5. octagon

6. pentagon

7. decagon

8. pentagon

9. heptagon

10. heptagon

11. pentagon

12. heptagon

13. nonagon

14. quadrilateral

15. heptagon